ELEC 372

Supplementary Problem Set #2

Not to be handed in

These problems form the foundation of Quiz #2

Amir G. Aghdam

1. Consider a system described by the nonlinear differential equation

$$\ddot{y}\ln x + \dot{x}(\dot{y})^{3/2} + x^2 y = 1$$

   Let x_0 and y_0 be positive real numbers.

   (a) Assuming that (x_0, y_0) is a system equilibrium point, find a relation between x_0 and y_0.

   (b) Linearize the system around the equilibrium (x_0, y_0).

2. Linearize the nonlinear differential equation

$$x(\ddot{y})^2 + x\dot{x}\dot{y} + x\sqrt{y} = 2$$

   around the equilibrium point $(x, y) = (1, 4)$.

3.

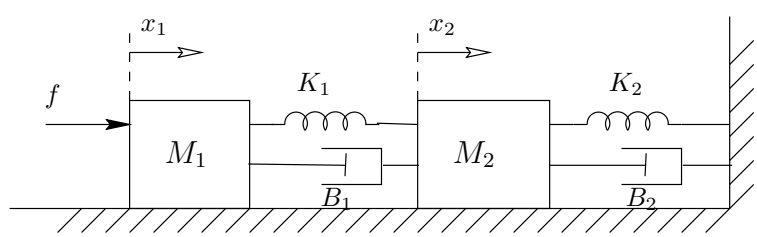

Figure 2.1: A mechanical translational system.

Write down differential equations describing the mechanical system of Figure 2.1.

4.

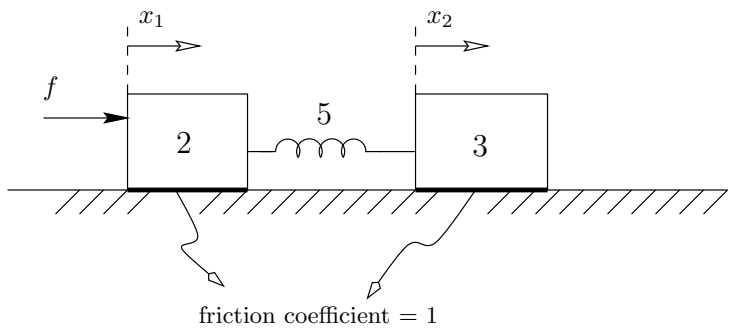

Figure 2.2: A mechanical translational system.

In the the mechanical system of Figure 2.2, the friction coefficient between each body and the surface is equal to 1. Find the transfer function $\frac{X_2(s)}{F(s)}$.

5.

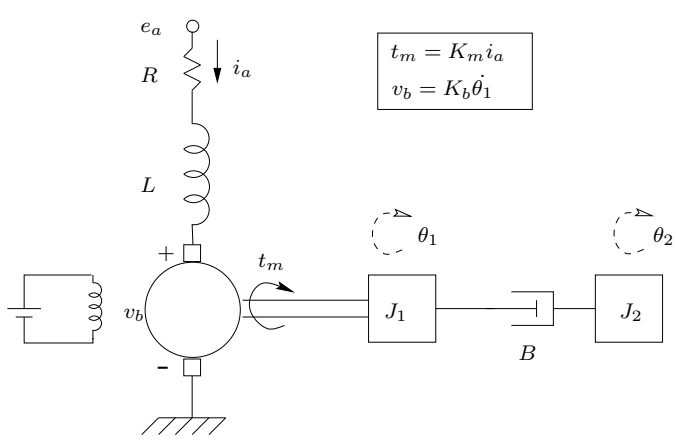

Figure 2.3: An electromechanical system.

In the electromechanical system of Figure 2.3, assume that all torque generated by the motor is delivered to the loads. Write down differential equations relating θ_1 and θ_2 to e_a.

6. In each of the block diagrams of Figure 2.4, find the transfer function $\frac{Y(s)}{U(s)}$.

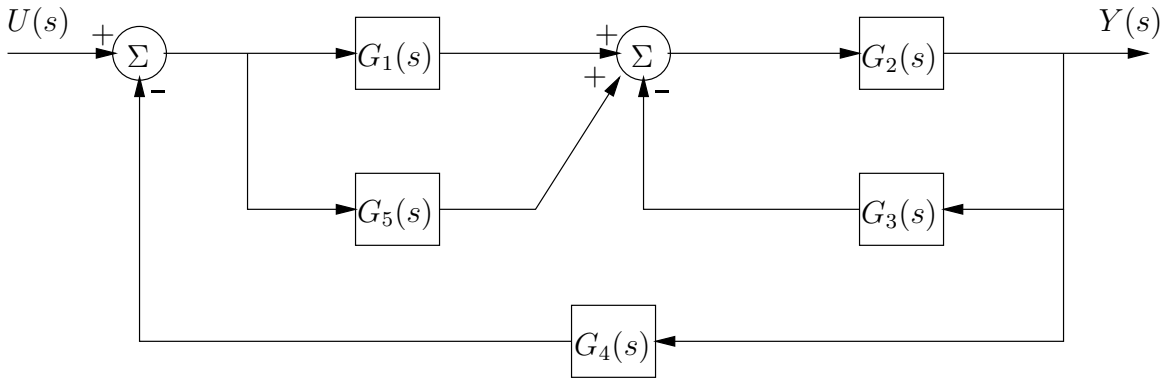

(a)

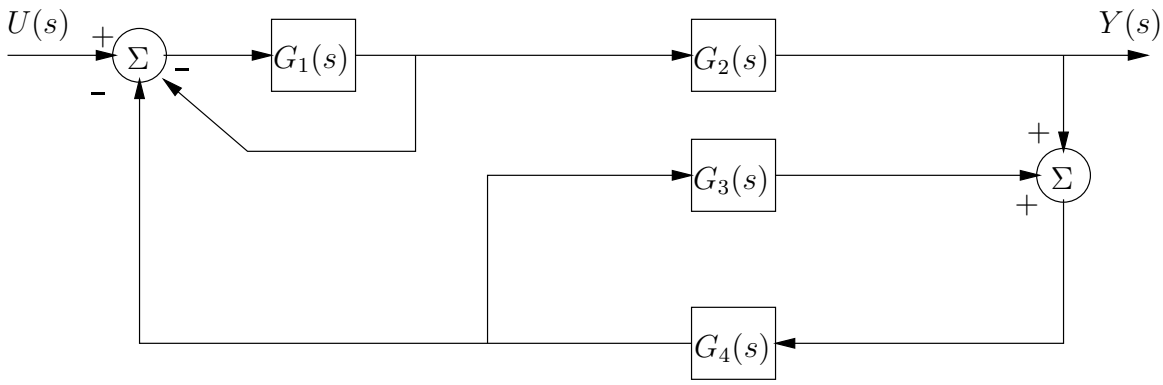

(b)

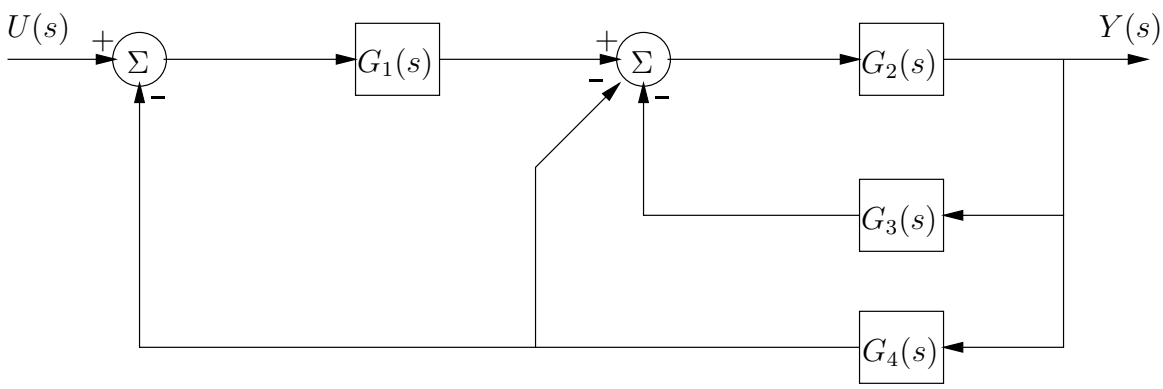

(c)

Figure 2.4: Block diagrams.